Let's continue with last day's lesson with another example.

Example 1: Given $y=-2(x+1)^2+8$, determine the vertex, the A of S, x & y-intercepts, domain, and range

a) Change to general form	f) Find x-intercepts. y-coordinate = 0
b) Determine x-coordinate of vertex	Graph function (congruent to $y=-x^2$) 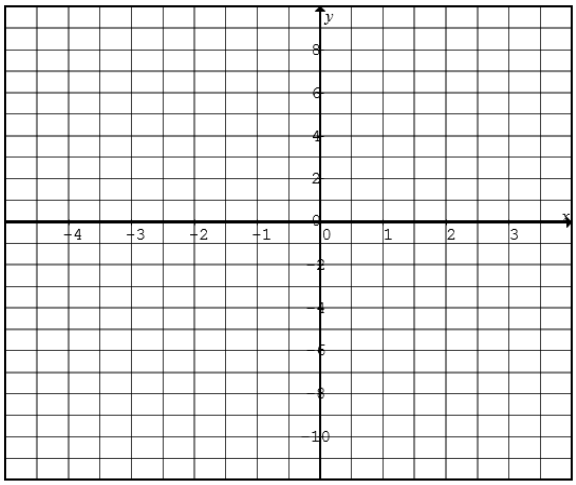
c) This is also equation for A of S	
d) Sub x-coordinate into equation and find 'y' to determine vertex	
e) Find y-intercept. x-coordinate = 0	g) Determine domain and range

Example 2: Given $y=-0.5x^2-3x-0.5$, determine the vertex, the A of S, x & y-intercepts, domain, and range

a) General form	b) X-coordinate of vertex

c) Equation for A of S d) Vertex e) Y-intercept f) X-intercept	Graph function 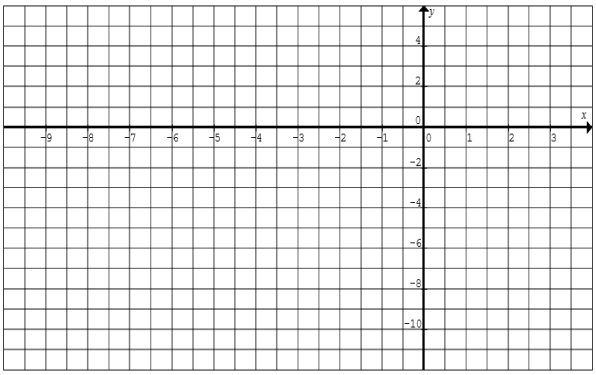 g) Domain and Range

Example 3: Alexandre Despatie is a world class Canadian Olympic diver. At the 2008 Beijing Olympics, his height (h), in meters, from one of his forward somersault dives from the 3 m springboard is given by $h(t) = -4.9t^2 + 6t + 3$, where (t) is the time in seconds after Despatie leaves the board.

a) Graph the function 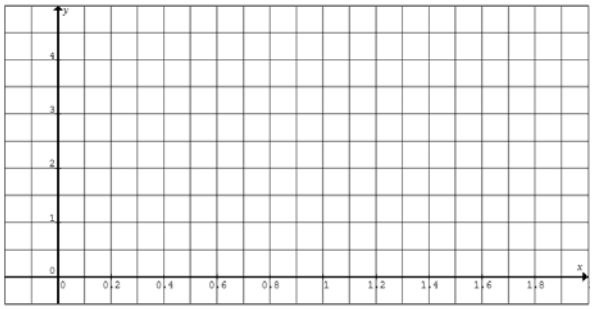 b) When will he reach his max height?	c) What is Despatie's max height? d) What is the y-intercept and what does it represent? e) What is the domain and range of Despatie's dive?

Example 4:

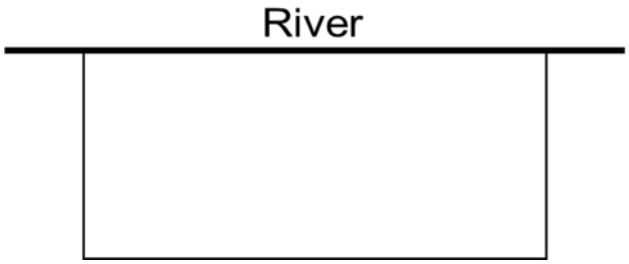

A rectangular lot is bounded on one side by a river and on the other three sides by a total of 80 m of fencing.

a) Use variables to represent the length, width, and area of the lot.
b) Write an equation in general form to represent the area of the lot.

c) What are the coordinates of the vertex and what do they represent?

d)

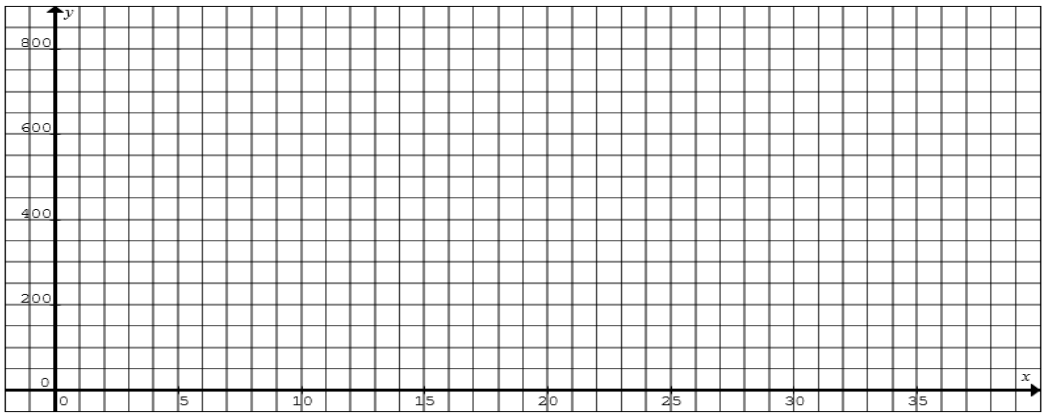

Graph the function

e) What is the domain and range of the function?

Homework: